Name:.....

Daily Word Problem

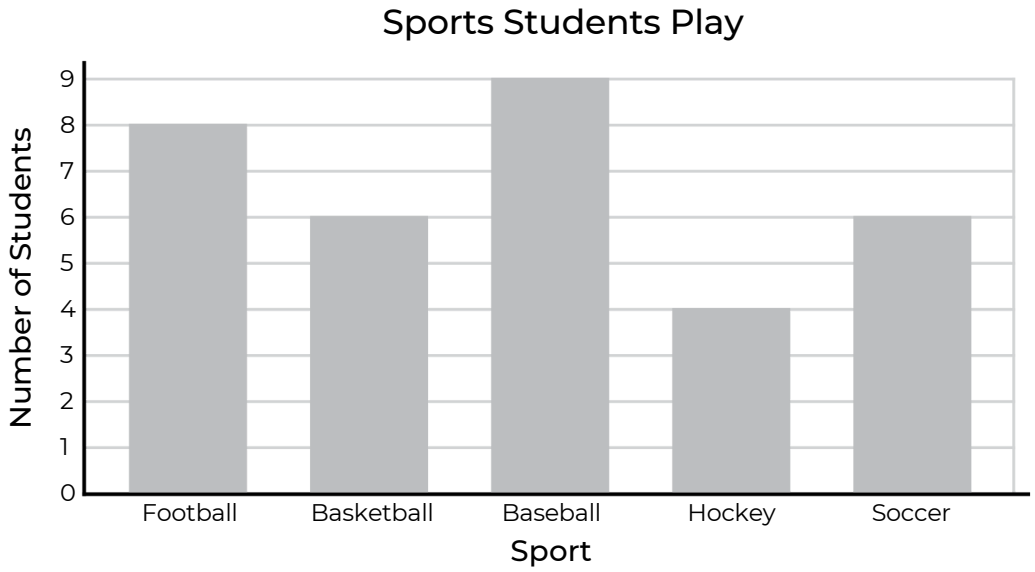

The following bar graph shows the information a third-grade class collected about the types of sports students play.

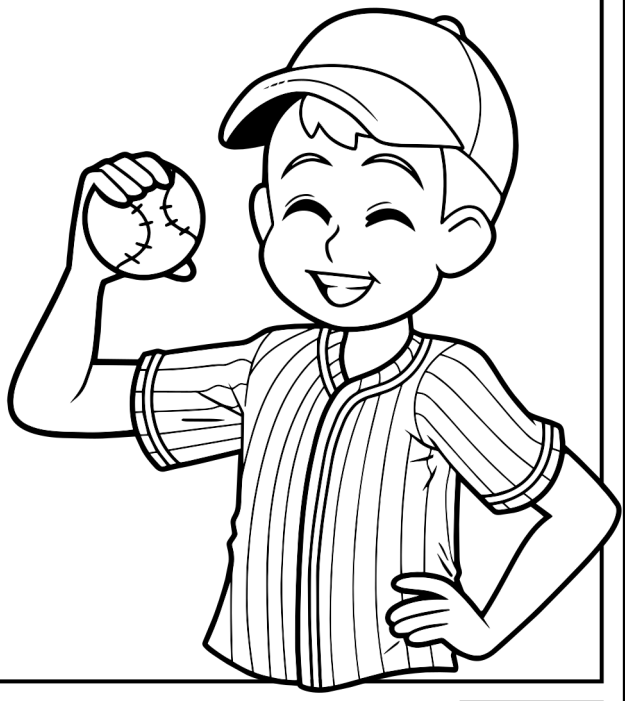

How many fewer students play soccer than football and baseball combined?

Show your work.

answer: _____

Name:.....

Daily Word Problem

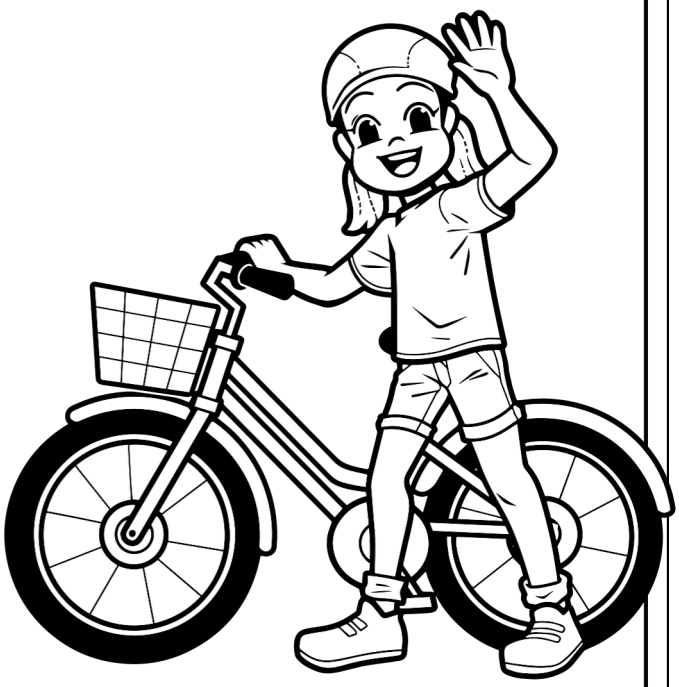

Amara rode her bike to meet her friends at the park at 4:30 p.m. It took her 13 minutes to ride her bike there. What time did Amara leave her house?

Show your work.

answer: _____

© StudyGuru24.com

Name:.....

Daily Word Problem

Carter's Construction Company is building two different bathrooms. Find the areas of both bathroom floors.

Bathroom 1

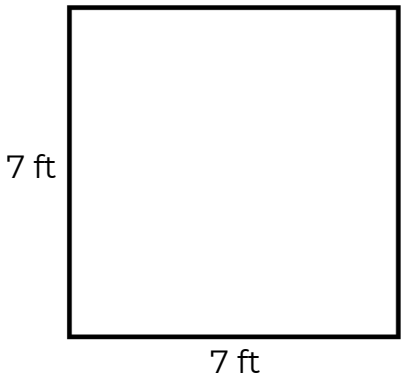

Bathroom 2

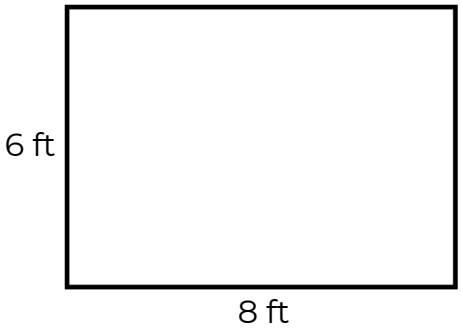

Area = _____ sq ft

Area = _____ sq ft

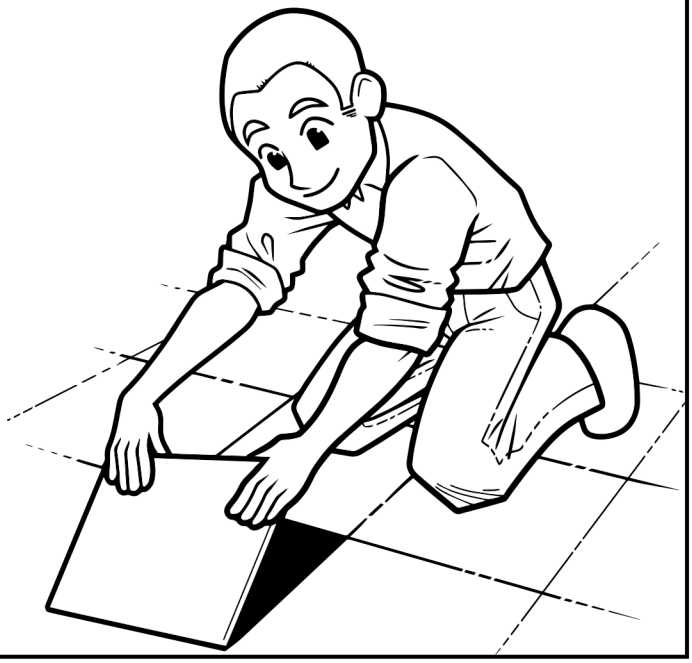

Which bathroom will need more tile to cover the floor?

Show your work.

answer: _____

© StudyGuru24.com

Name:.....

Daily Word Problem

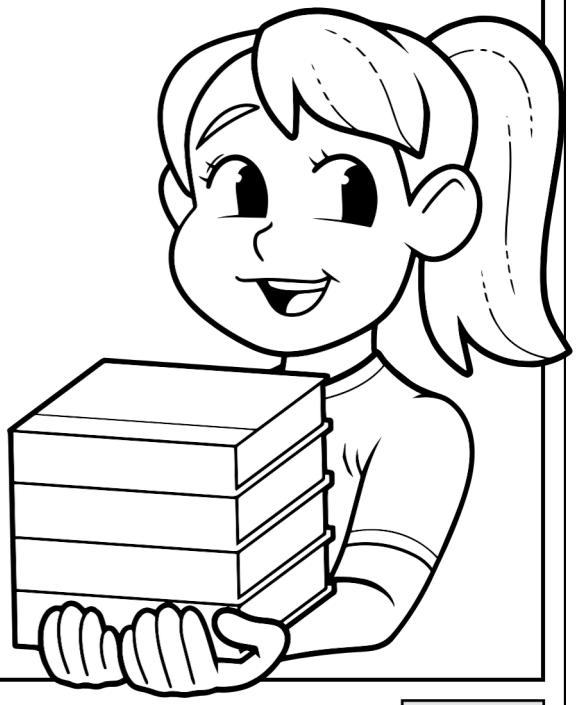

Anima's collection of 180 books fits on her large bookcase.
The bookcase fits 30 books on each shelf.
The bookcase is full.
How many total shelves are there on the bookcase?

Show your work.

answer: _____

© StudyGuru24.com

Name:.....

Daily Word Problem

A bulletin board has an area of 24 square feet.
If we know that the longer side of the bulletin board is 8 feet, what is the length of the shorter side?

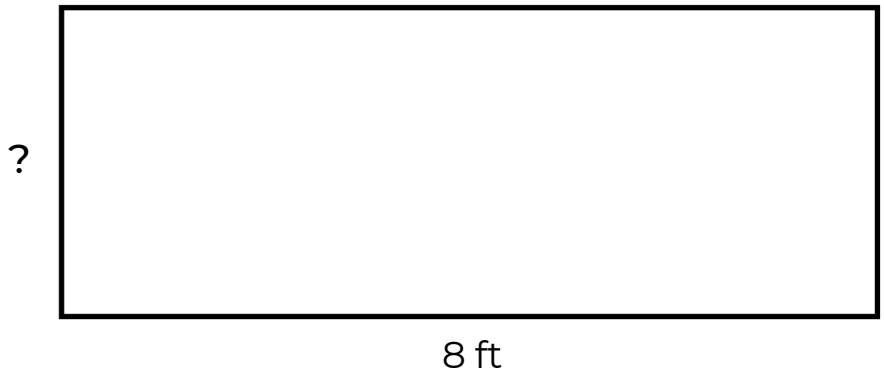

Show your work.

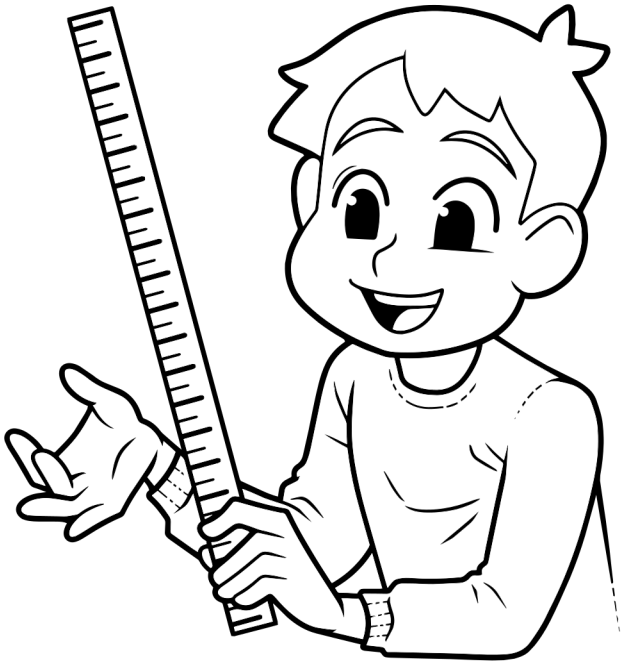

answer: _____